How Many?

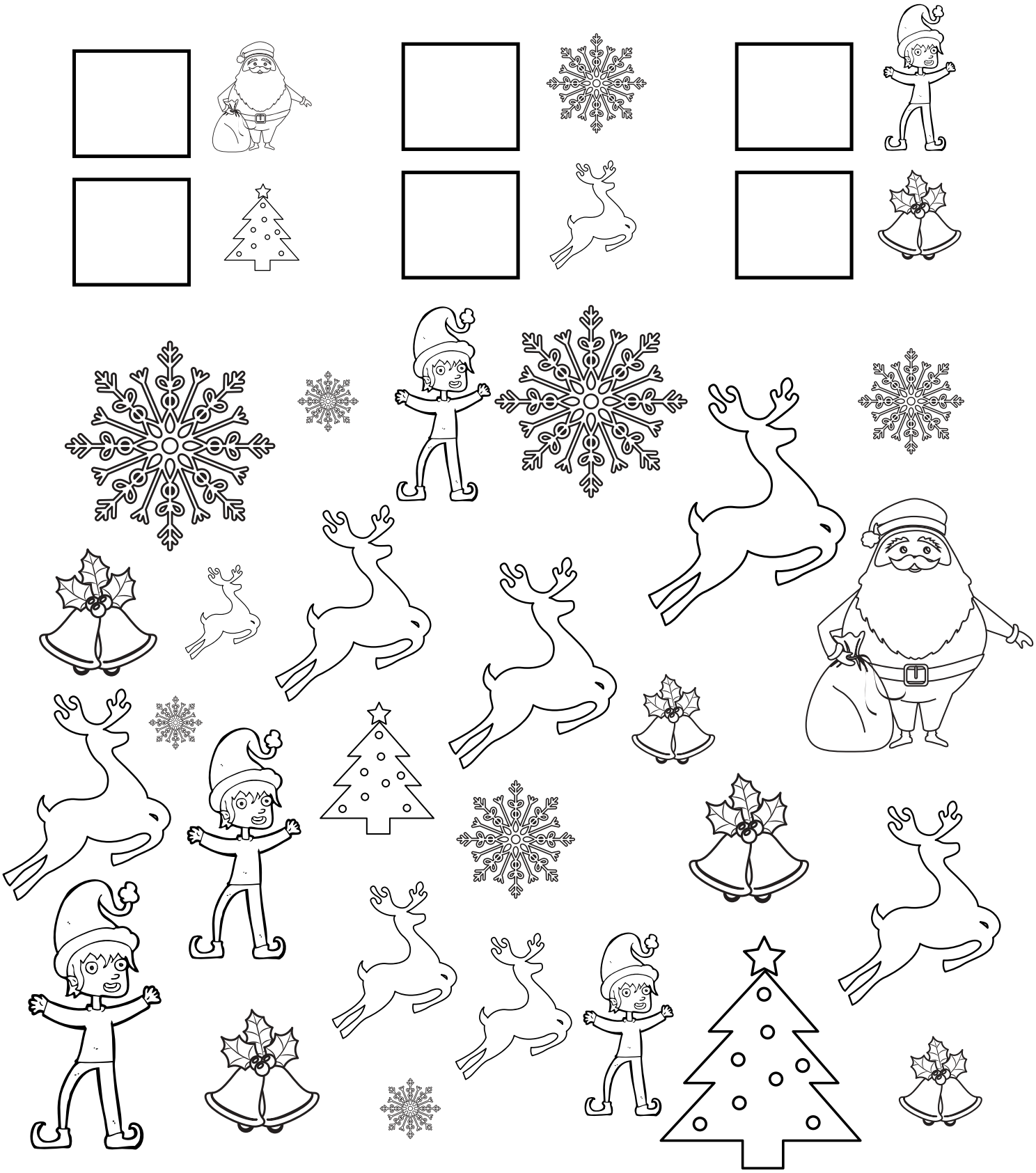

Count how many of each of these Christmas items

diythought.com

Which item has the most? Which item has the least?