Narwhal Bonds to 10

Work out the bonds (number pairs) to 10

0 +___

1 +___

9 +___

4 +___

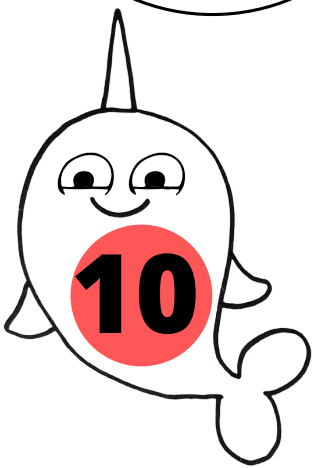

6 +___

8 +___

5 +___

2 +___

3 +___

10 +___

7 +___