Subtracting Narwhals

Cross off the narwhals to work out these takeaway equasions

3 - 2 =

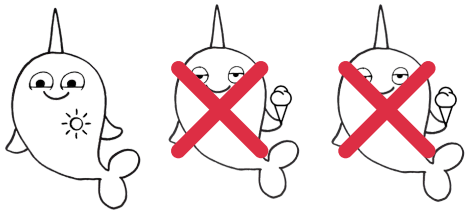

5 - 3 =

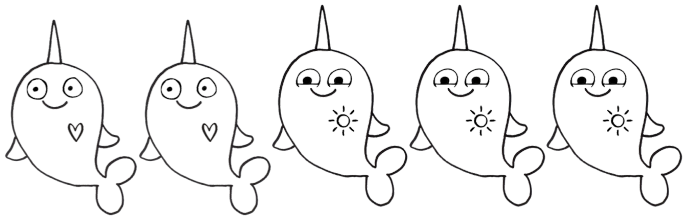

4 - 1 =

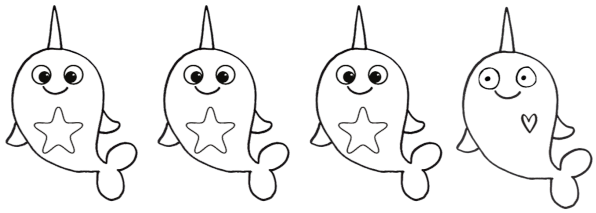

8 - 5 =

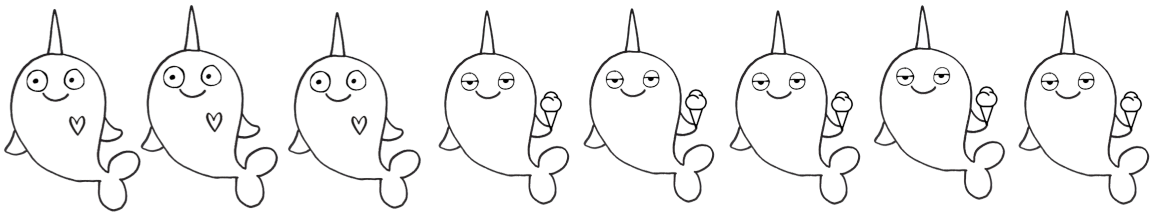

10 - 5 =

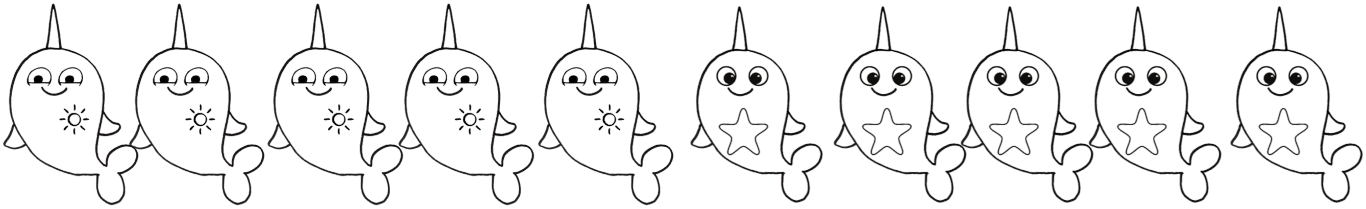